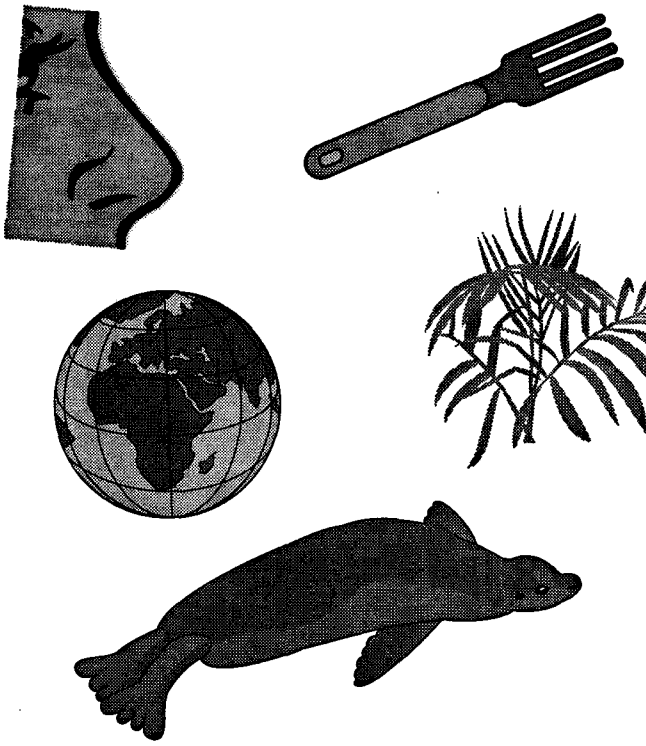

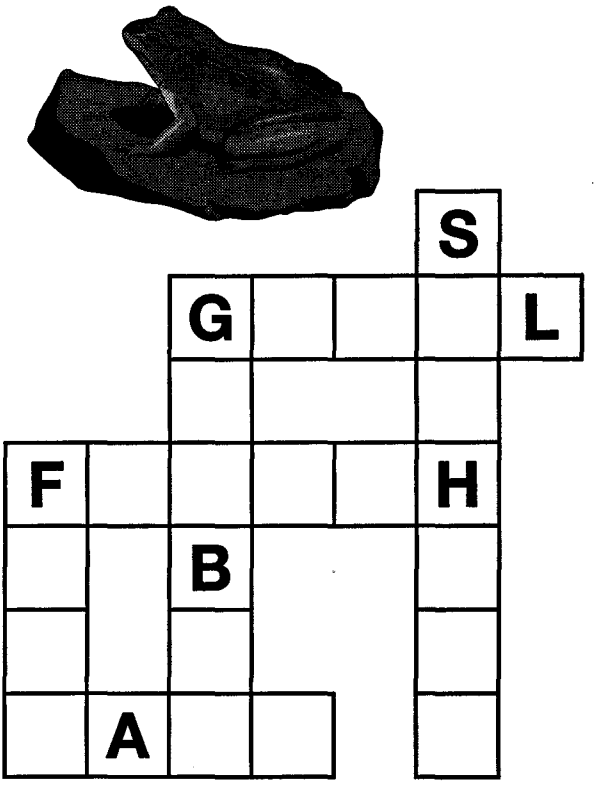

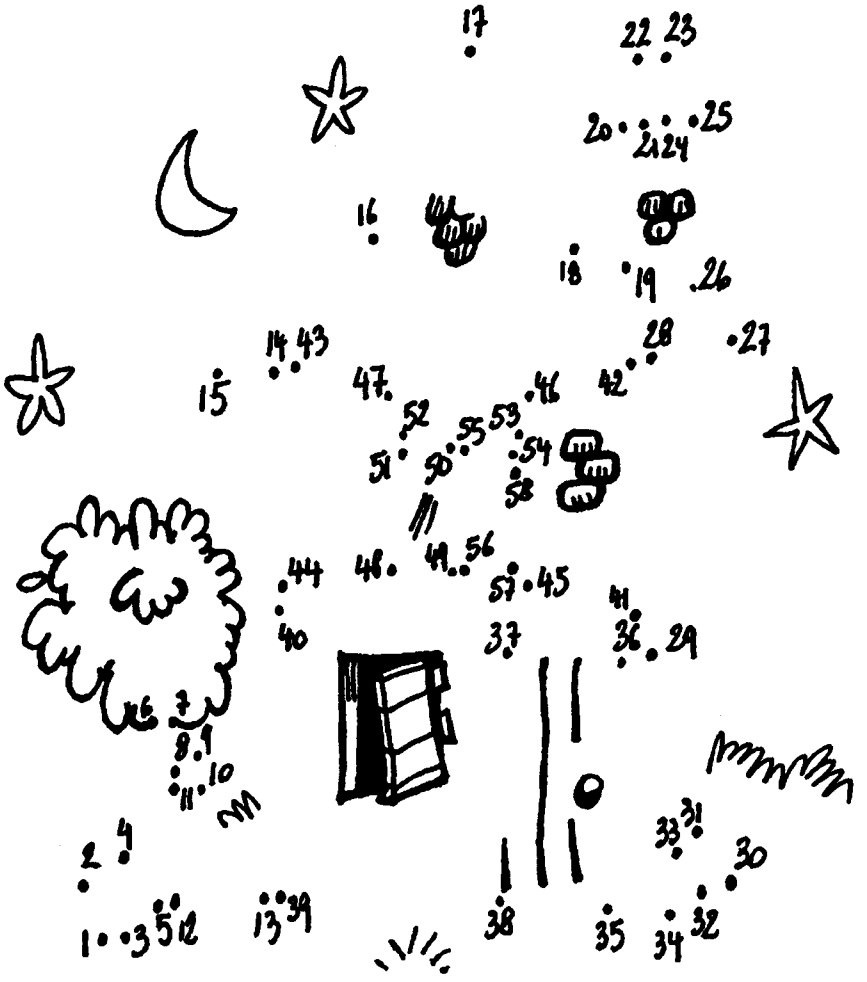

Wer oder was sind wir? Trage unsere Namen in das Diagramm ein.

Was kommt zum Vorschein, wenn du die Punkte von 1 bis 58 miteinander verbindest?